Date - 23-4-20

ASSIGNMENT - 5 (PART - B)

SUBJECT - MATHS

CLASS - LKG

1- Write counting from 1 to 50.

2-

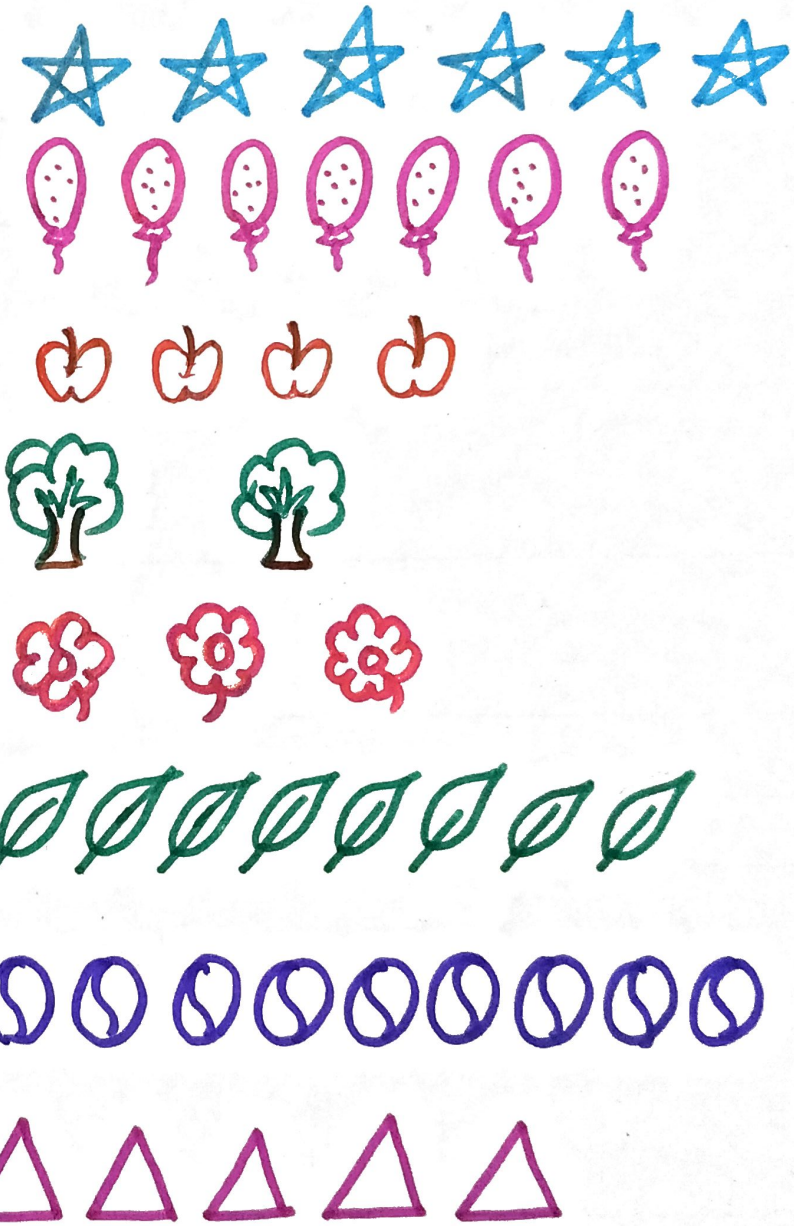

Match the following.

a- 7

b- 4

c- 2

d 6

e 9

f 5

g- 3

h- 8

Do practice at your home

REDMI NOTE 6 PRO
MI DUAL CAMERA